# Fractions Apply It

Color in the shape to equal the fraction written below.

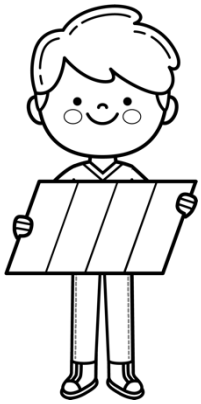

$\frac{1}{4}$

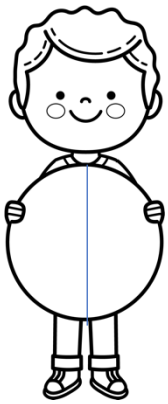

$1$

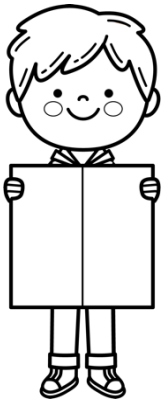

$\frac{1}{2}$

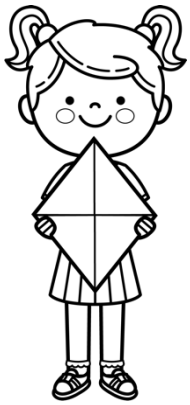

$\frac{2}{4}$

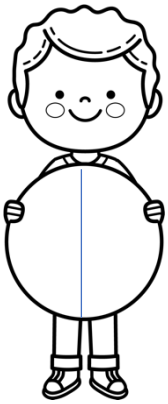

$\frac{1}{2}$

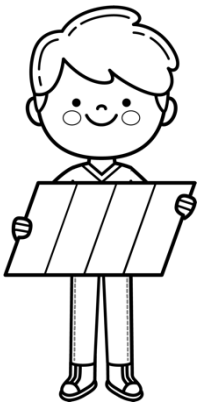

$\frac{3}{4}$

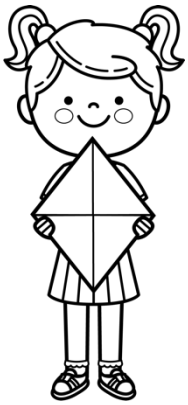

$1$

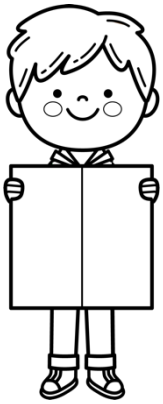

$1$

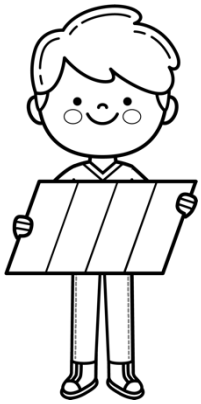

$\frac{2}{4}$

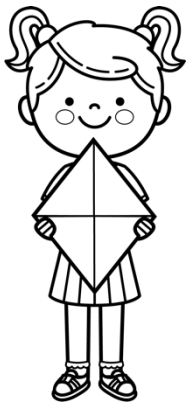

$\frac{1}{4}$

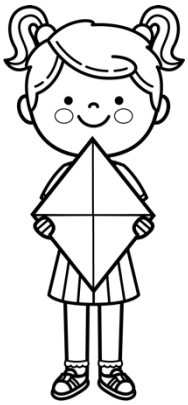

$\frac{3}{4}$

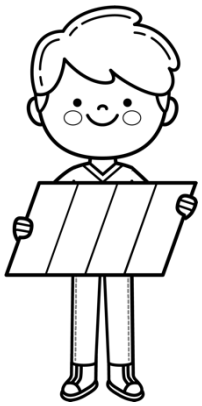

$1$